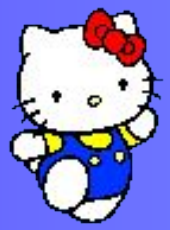

Count from 1 to 10

1 2 3 4 5 6 7 8 9 10

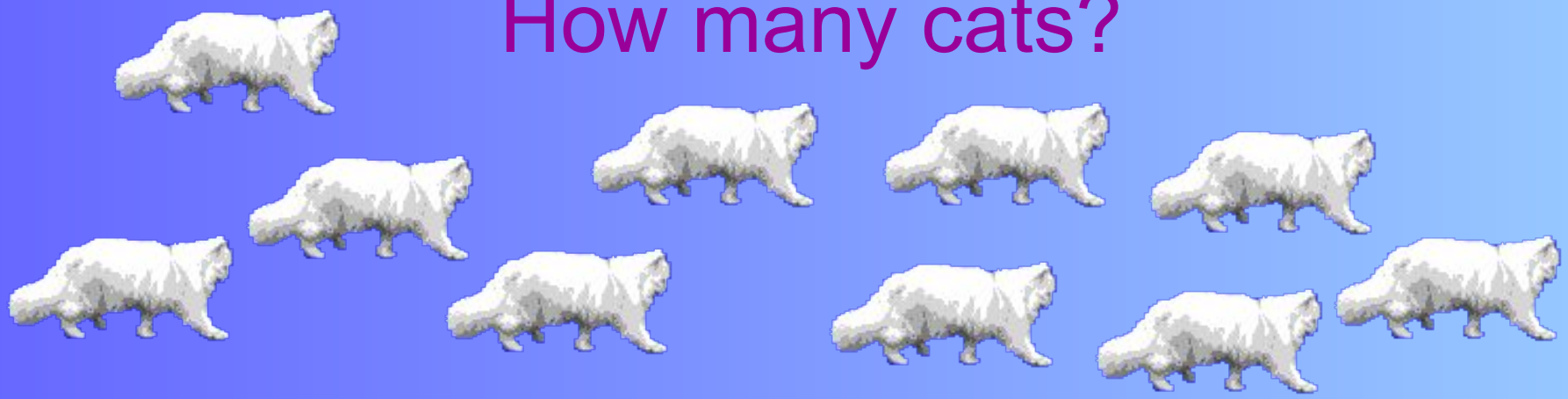

How many cats?

10 9 8 7 6 5 4 3 2 1 0

Назови числа, которые делятся на :

2 и 3

What is the next numeral?

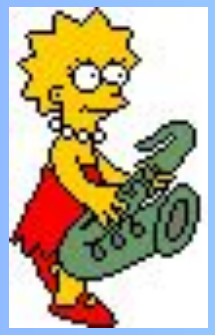

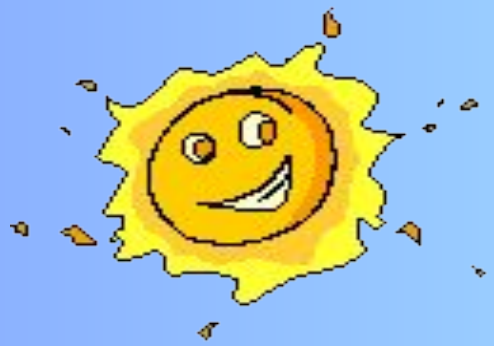

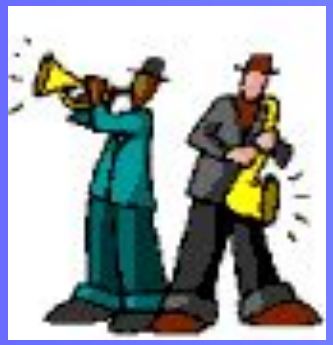

- 3,... 1,...
- 9,... 6,...
- 5,... 7,...
- 8,... 4,...

0,1,3,6....

Read the sums

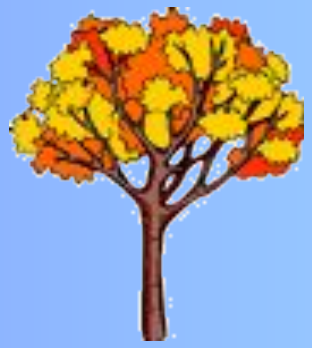

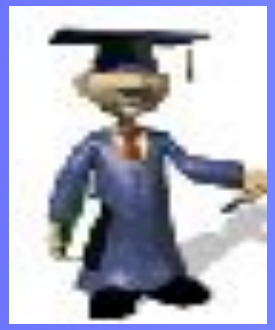

- 3 + 5 = 8
- 3 + 7 = 10

10 – 5 = 5

9 - 7 = 2

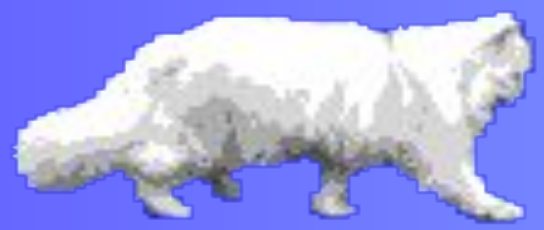

Do the sums:

- 3 + 5 = ?
- 2 + 6 = ?
- 7 + 2 = ?
- 1 + 4 = ?

9 – 4 = ?

7 – 3 = ?

5 – 4 = ?

8 – 8 = ?

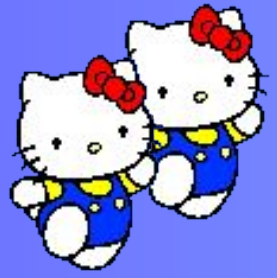

For fun !

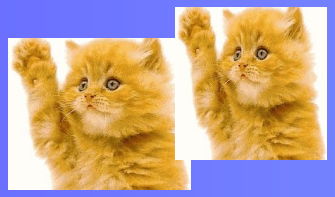

+

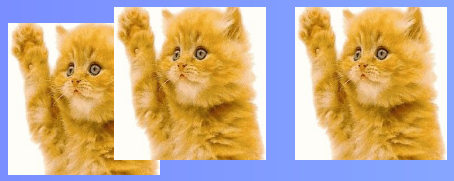

=

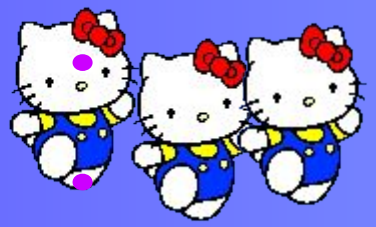

+

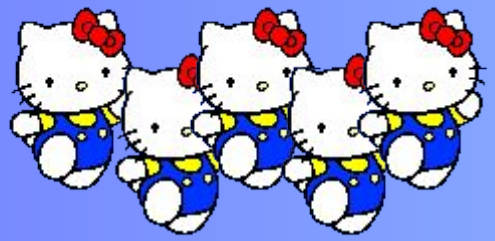

=

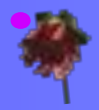

+

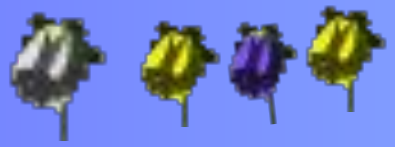

=

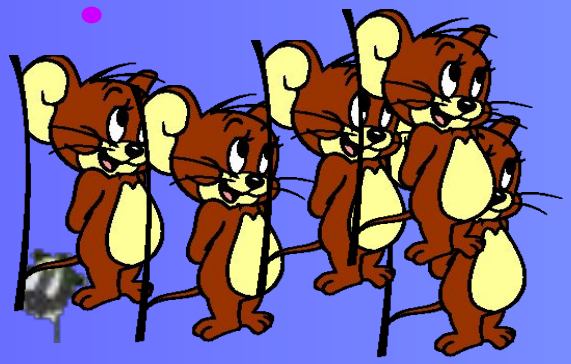

+

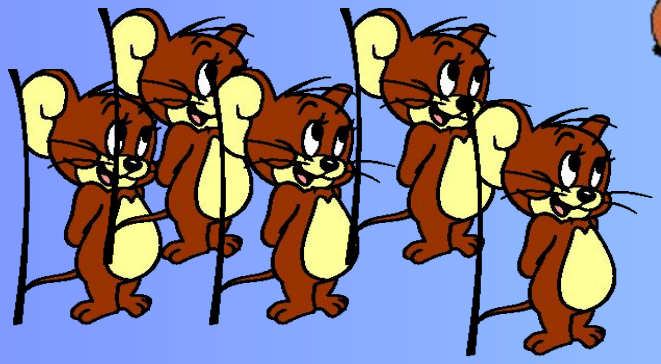

=

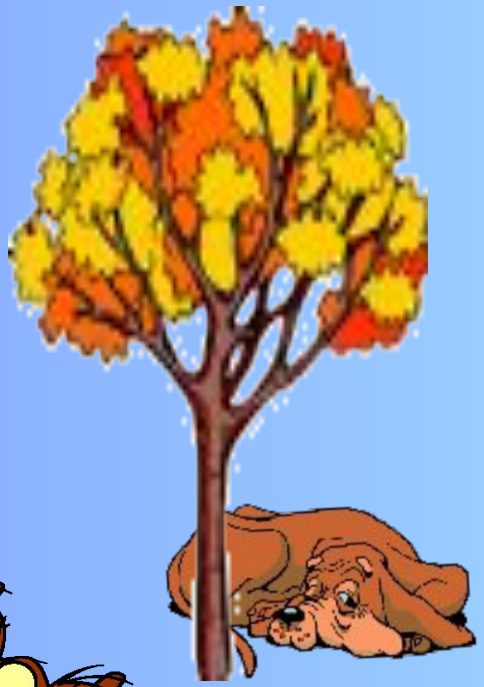

FOR FUN!

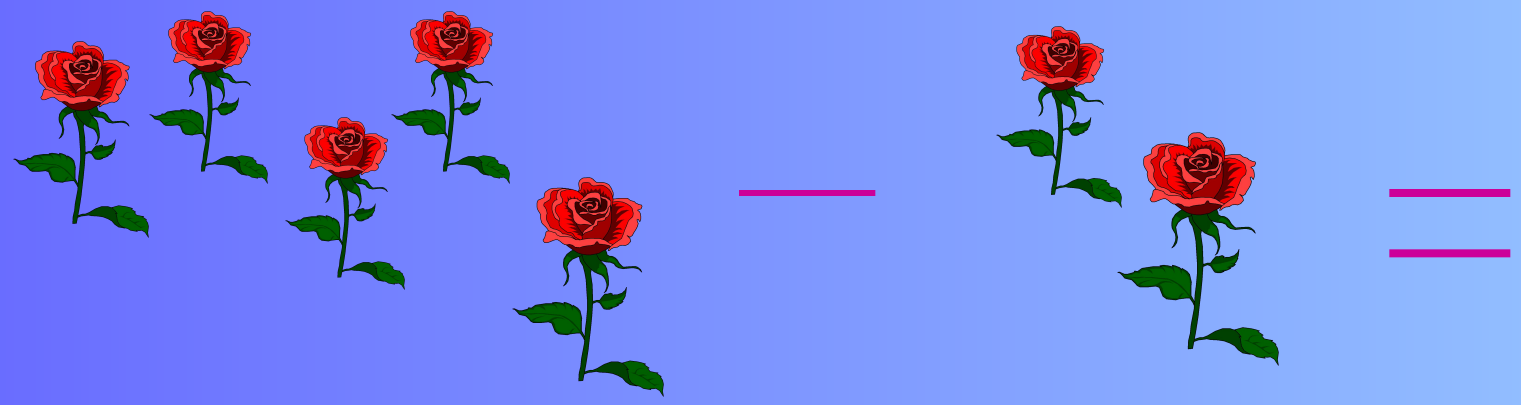

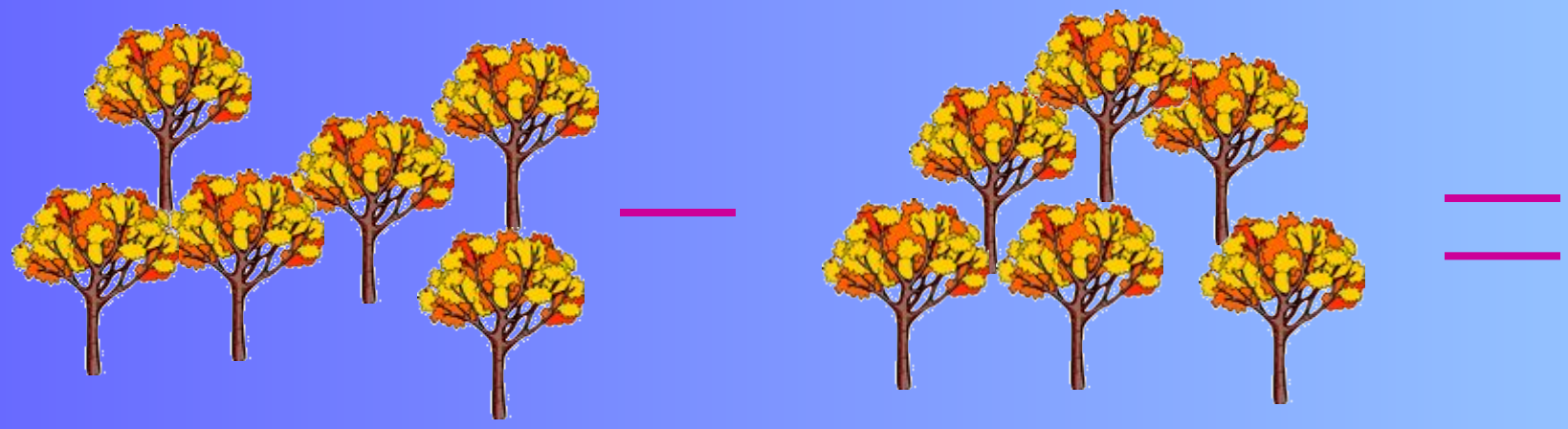

Try to remember!

8

7 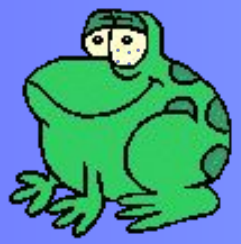

5 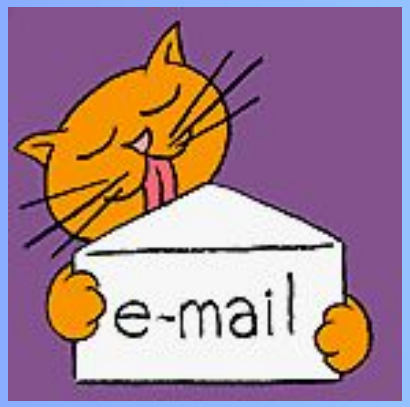

9 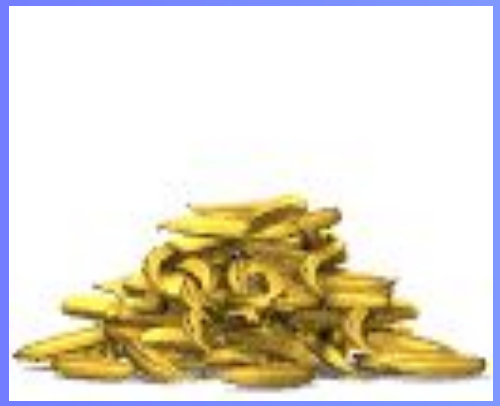

3 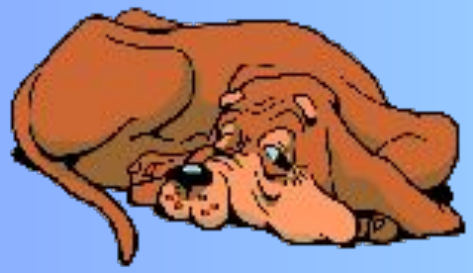

Guess the word

- 10 3 5 7 2

  2 + 5 = l

  10 – 7 = a

  8 – 6 = e

  9 + 1 = t

  8 – 3 = b

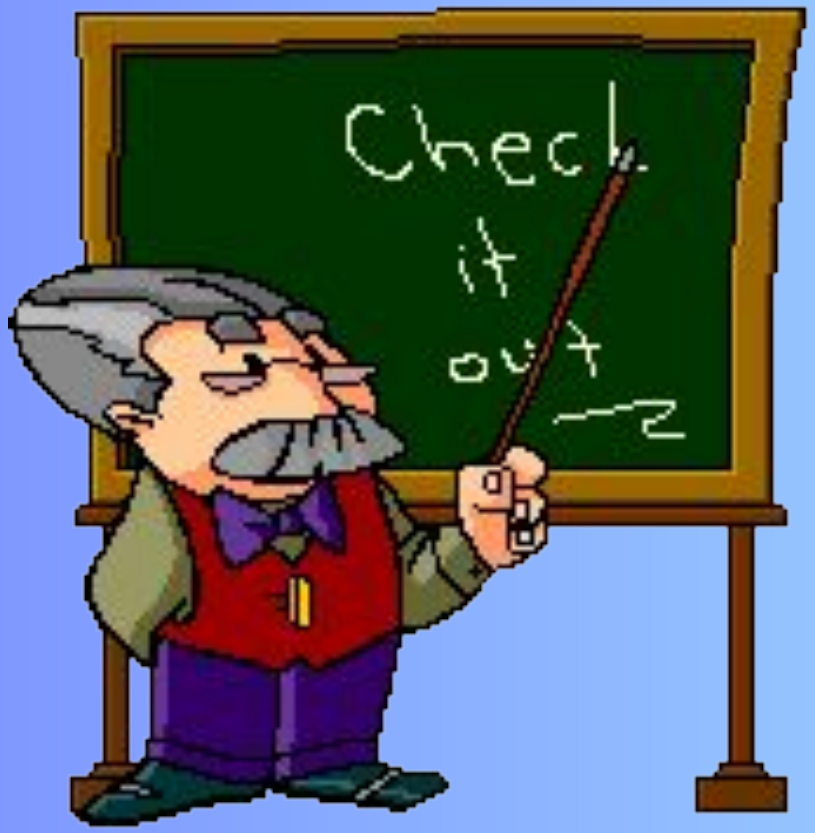

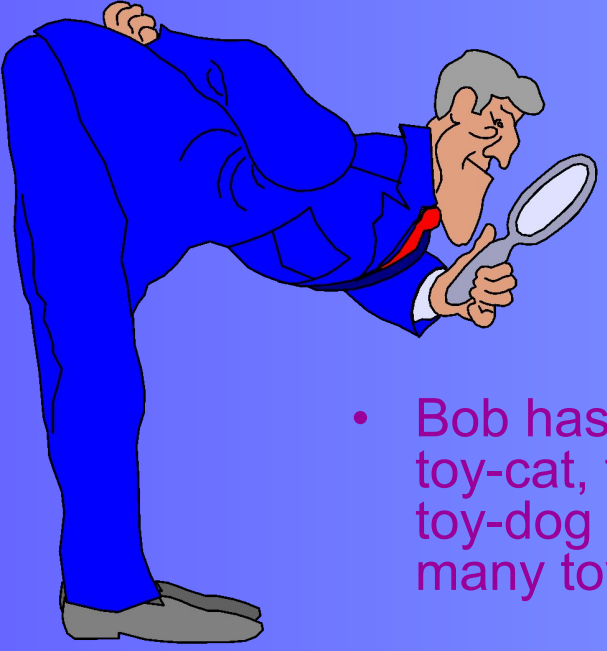

How many?

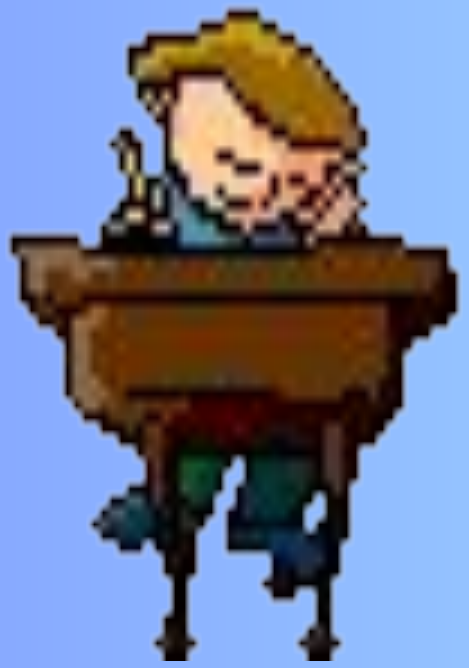

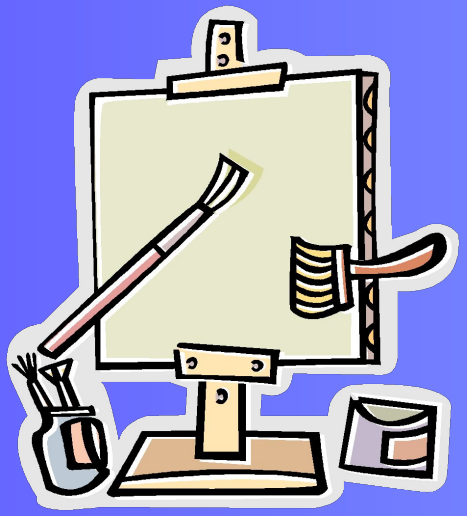

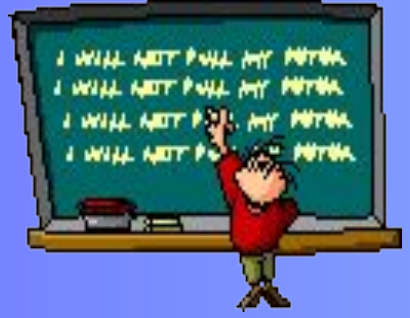

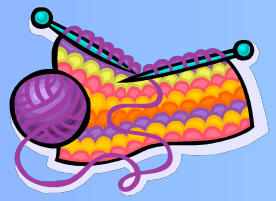

- Bob has got two balls, one toy-cat, three dolls, one toy-dog and two toy-cars. How many toys has Bob got?

- Ann has got ten toys: three balls, four dogs , one cat and dolls. How many dolls has Ann got?

THE END

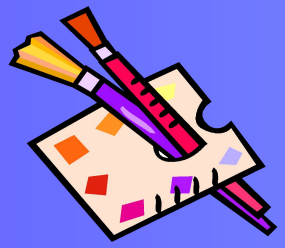

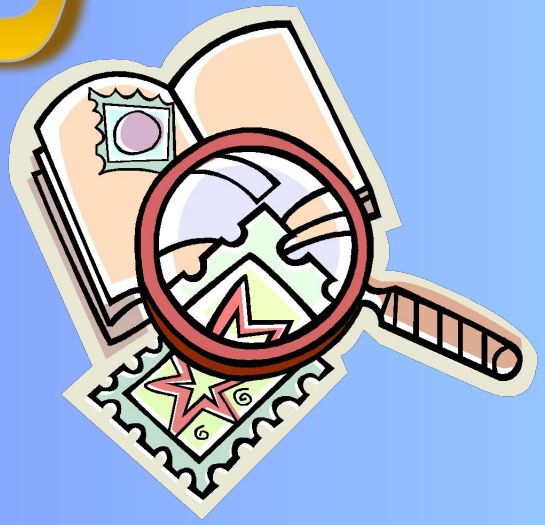